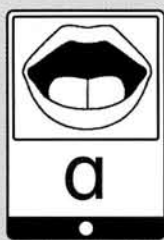
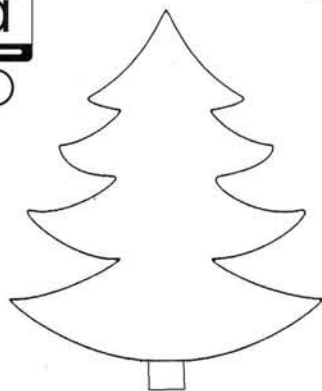



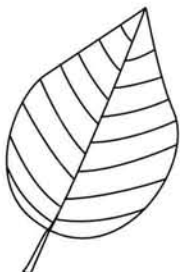
oder
?



3




1



2



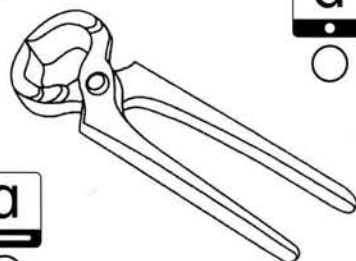
4




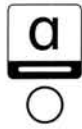
5




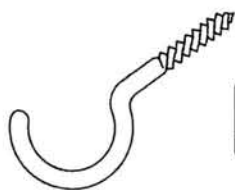
6




7




8




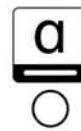
9




10



11



12



1



2



3



4



5



6



7



8



9



10



11



12

