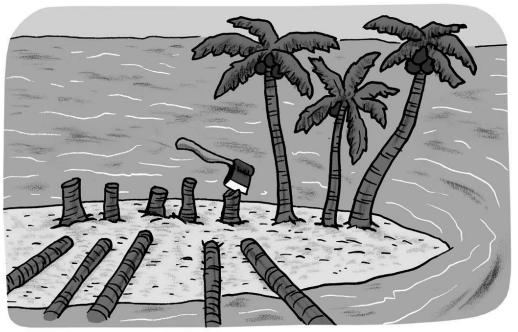

Schreibe die Rechnung.

8 – 5

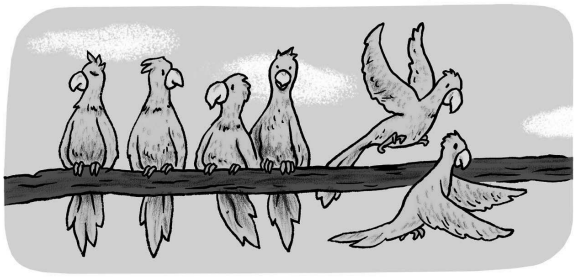

6 – 2

Fp:	Risiko: ≥ 2

Rechengeschichten 17

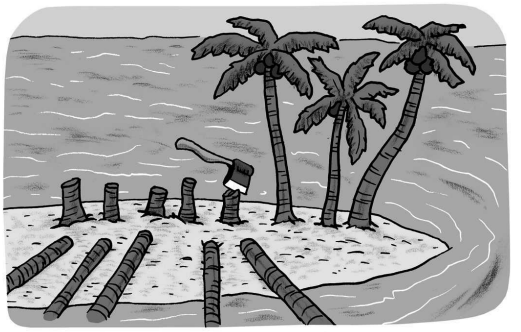

Schreibe die Rechnung.

8 – 5

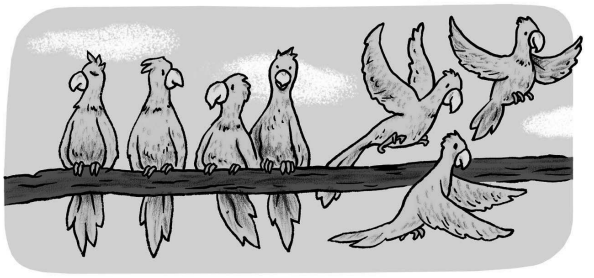

7 – 3

Fp:	Risiko: ≥ 2

Rechengeschichten 17

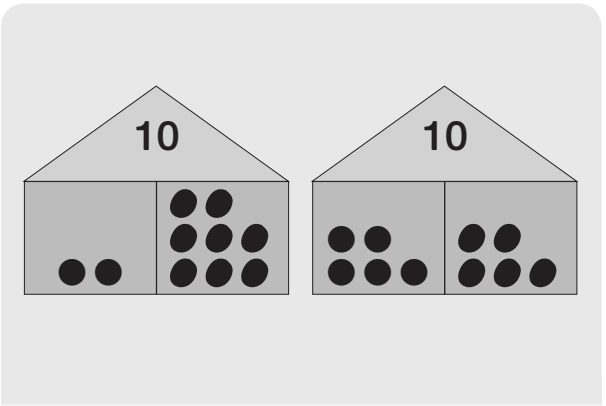

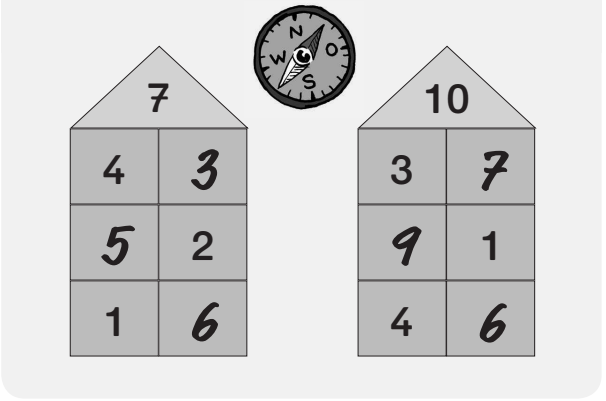

Wie viel fehlt?

18

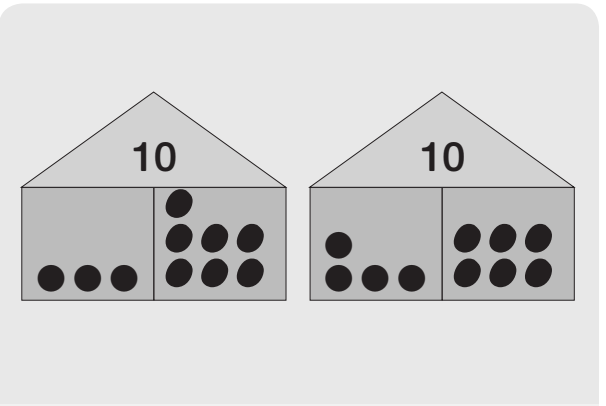

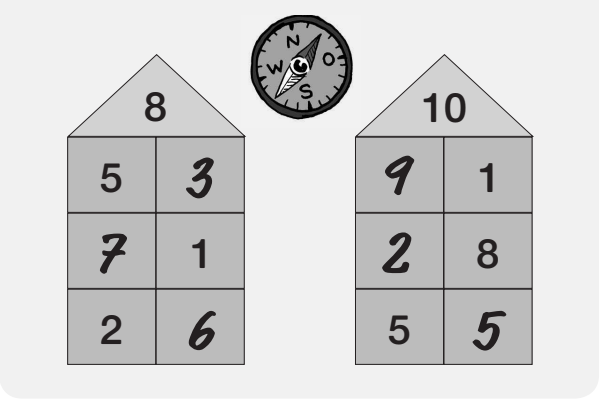

Wie viel fehlt?

18

© Persen Verlag GmbH, Buxtehude